Nombre: .....

Fecha: ..... **Curso:** .....

Reloj digital & Reloj analógico

Lee la hora que marca cada reloj analógico y anota la letra del reloj digital que le corresponde.

1. 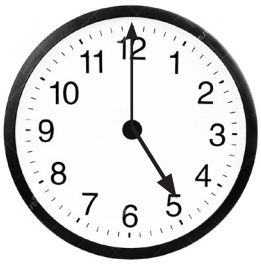

2. 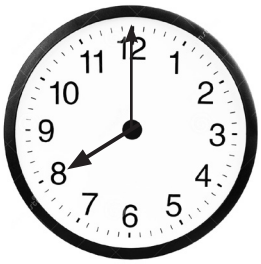

3. 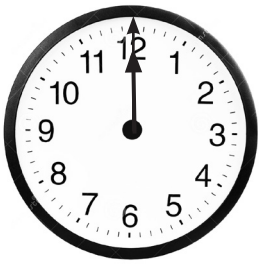

4. 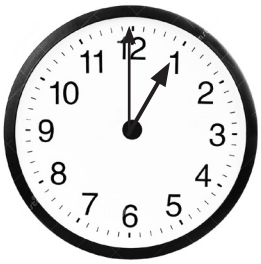

5. 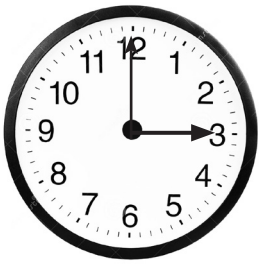

6. 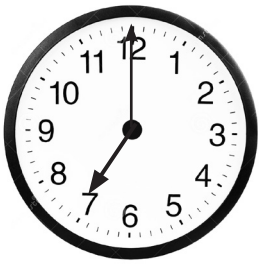

7. 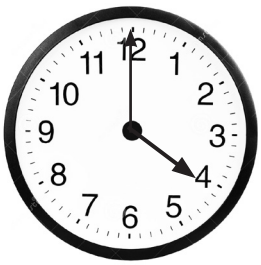

8. 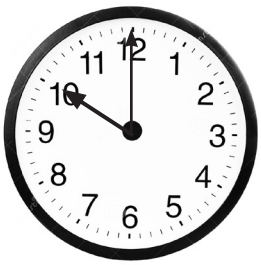

9. 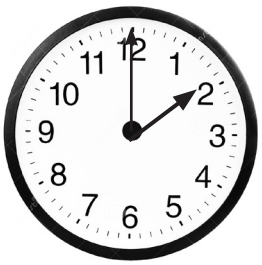

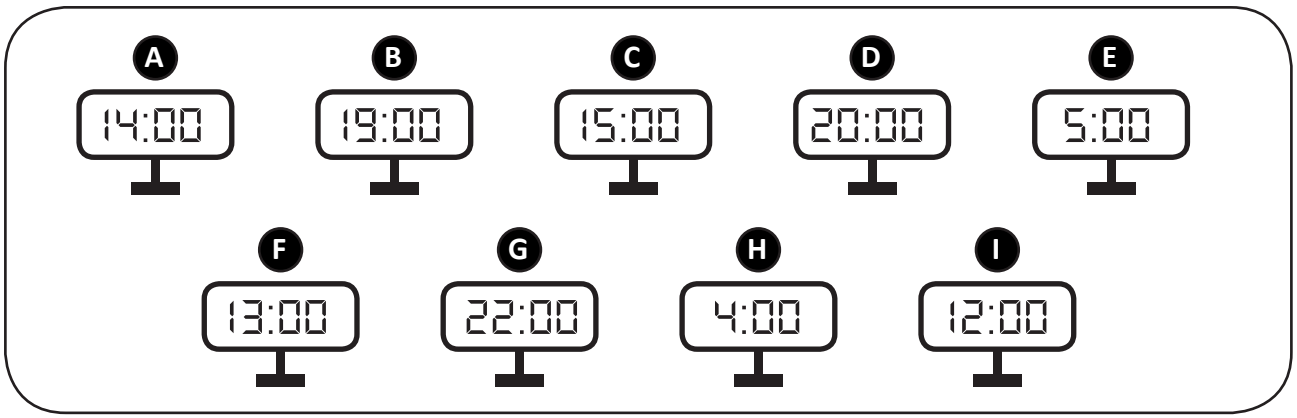

www.recursosdocentes.cl