Nombre: .....

Fecha: ..... **Curso:** .....

Hora en punto / Hora y media

Escribe con palabras la hora que marca cada reloj.

1.
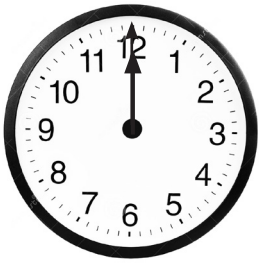

2.
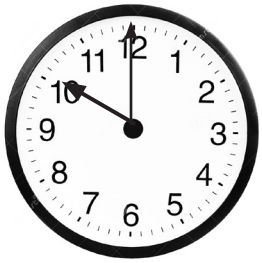

3.
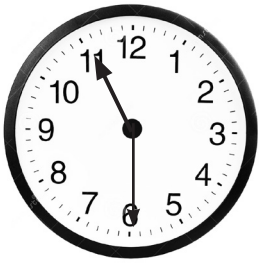

4.
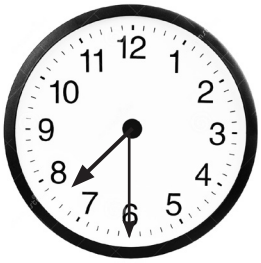

5.
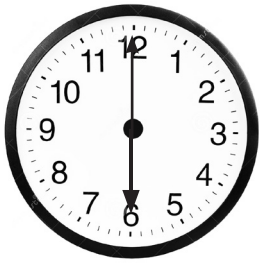

6.
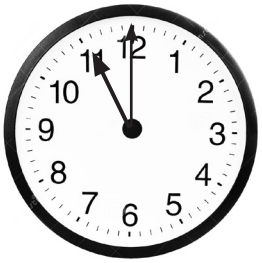

7.
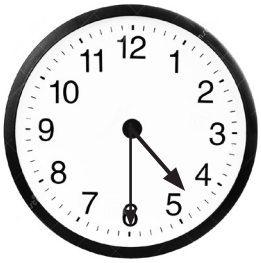

8.
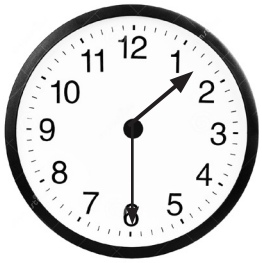

9.
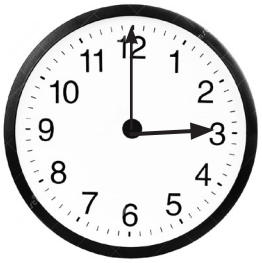

10.
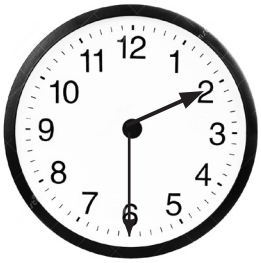

11.
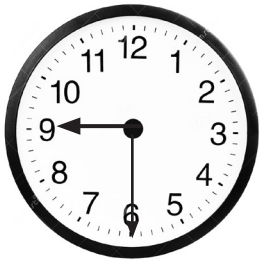

12.
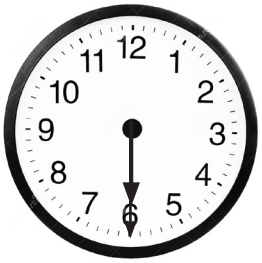

www.recursosdocentes.cl