Nombre: .....

Fecha: ..... **Curso:** .....

Decimales

Escribe el decimal que representa la parte pintada en cada caso.

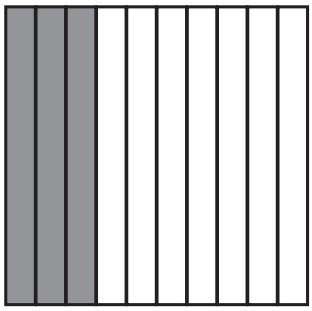

.....

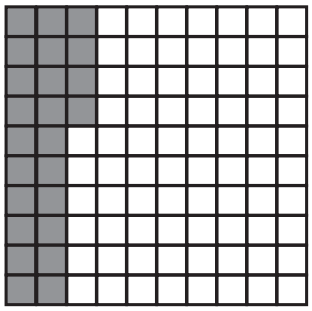

.....

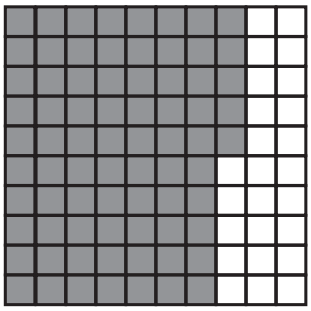

.....

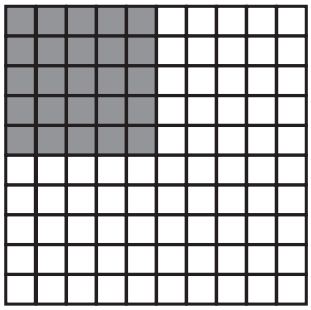

.....

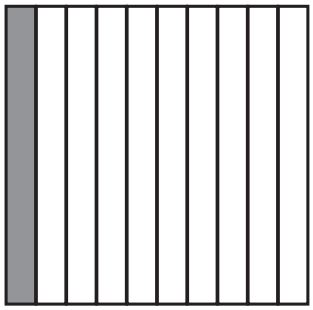

.....

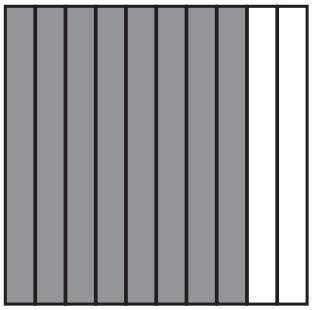

.....

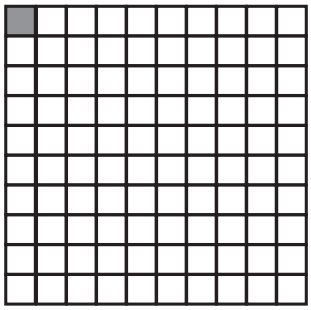

.....

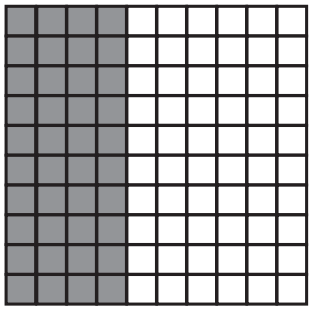

.....

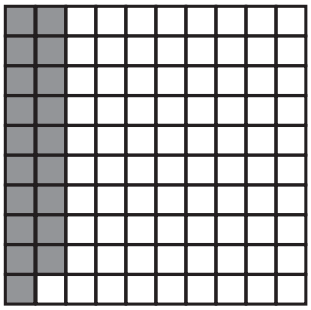

.....

www.recursosdocentes.cl